Reception Resources

Wk beg 22.6.20

Under the sea

Monday 22nd June 2020

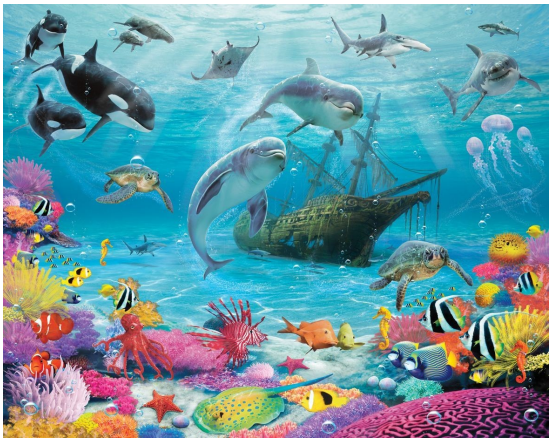

Can you write a list of creatures that live under the sea?

Monday 22nd June 2020

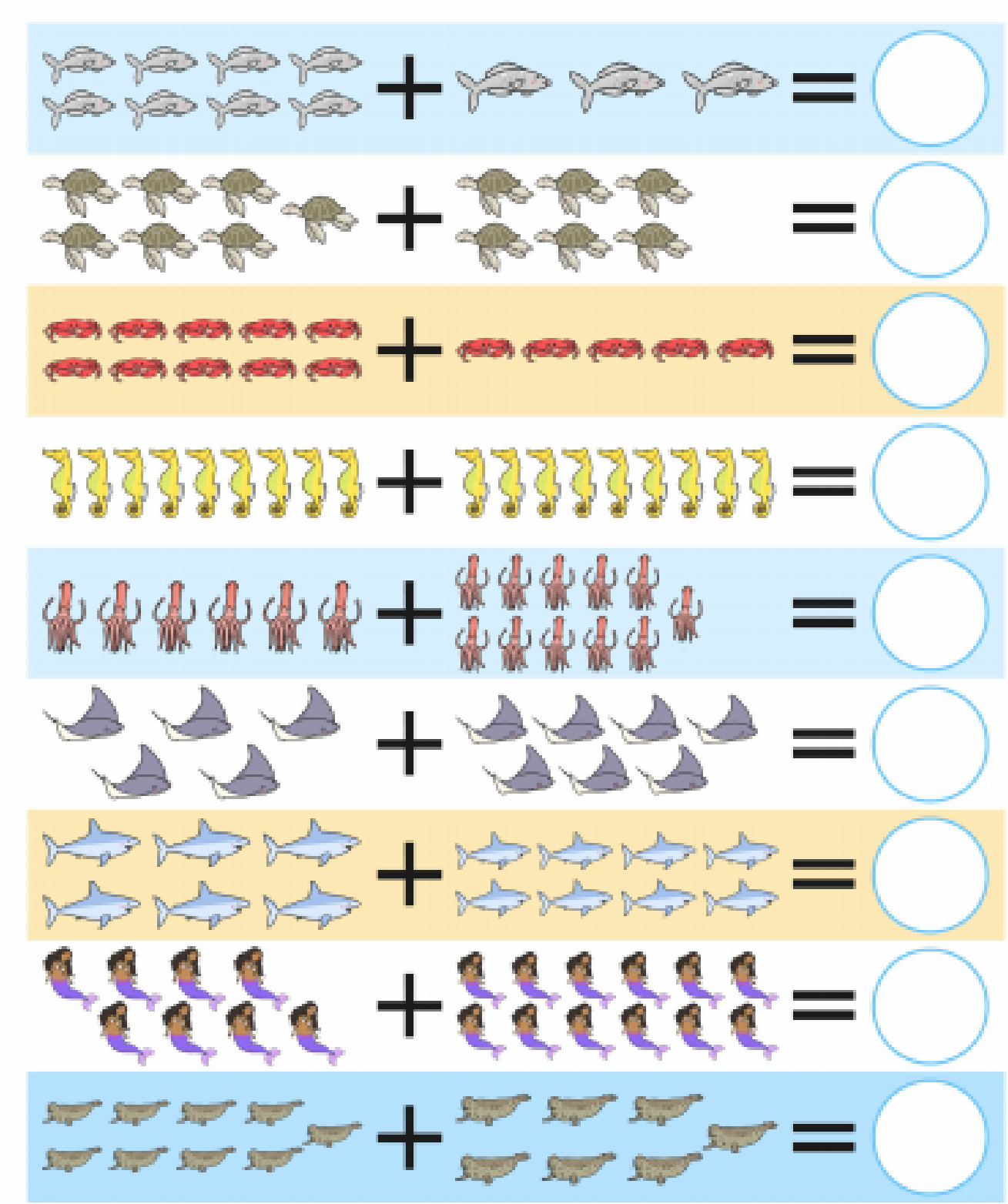

Can you count how many sea creatures there are altogether each time? Remember to keep the number in your head and count on.

Tuesday 23rd June 2020

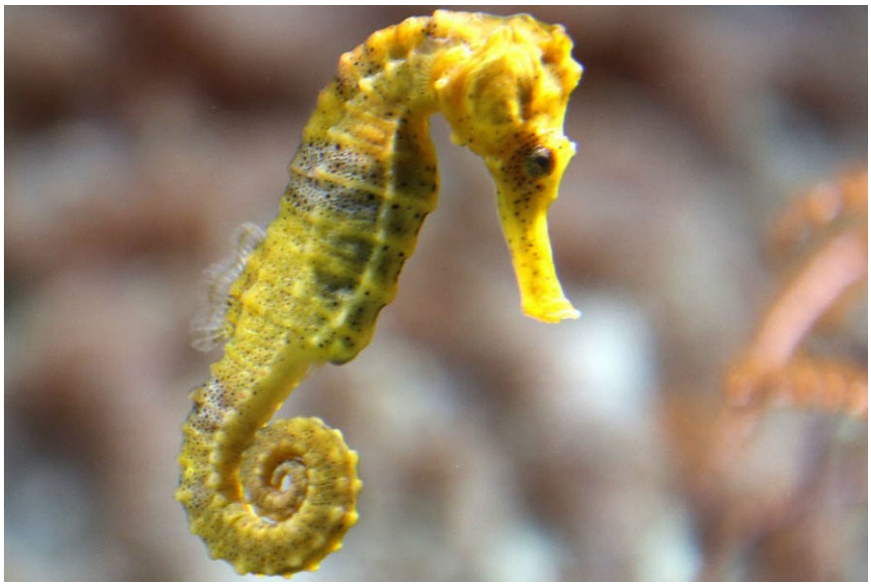

Can you write some sentences of information about a seahorse?

Tuesday 23rd June 2020

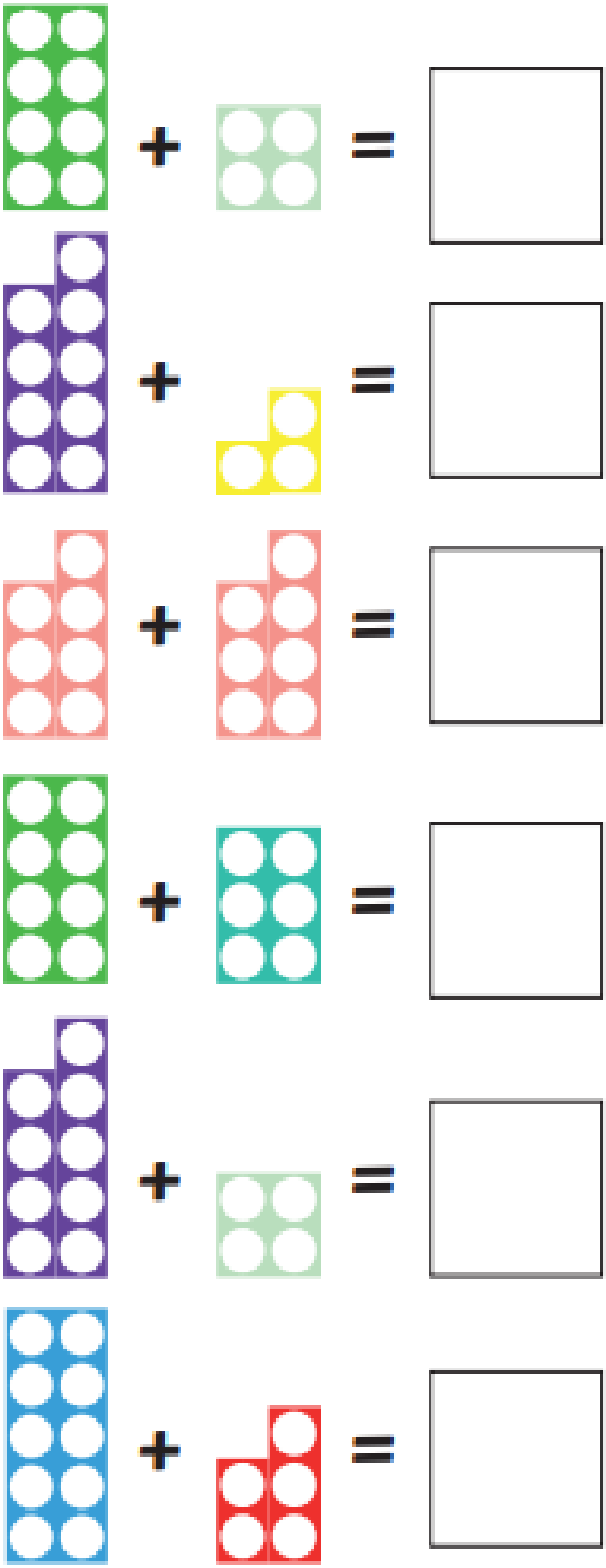

Can you add the two pieces of Numicon to see how many there are altogether?

Wednesday 24th June 2020

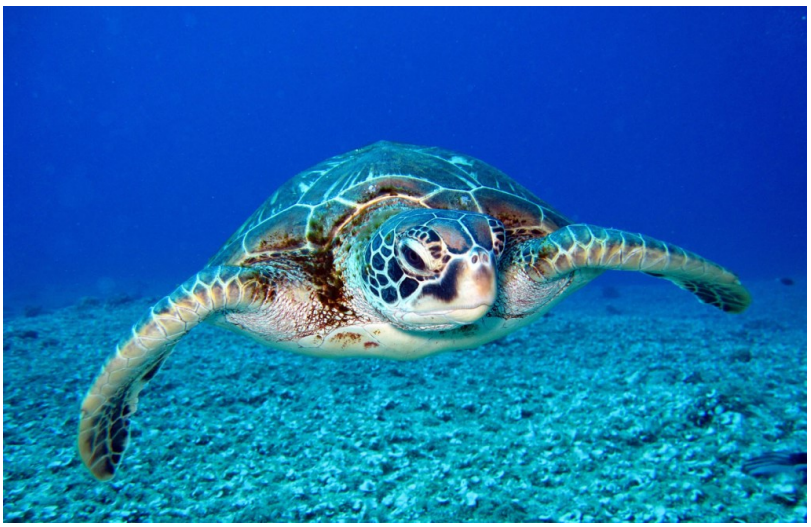

Can you write some sentences of information about a turtle?

Wednesday 24th June 2020

Can you count the objects and write the answer in the box. Add the second number, how many do you have altogether?

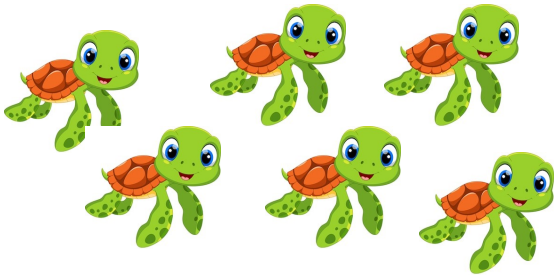

+ 5=

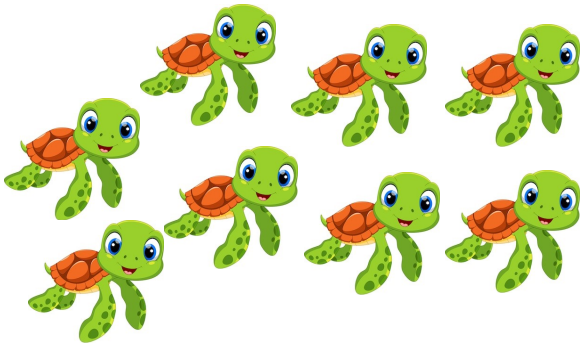

+ 4=

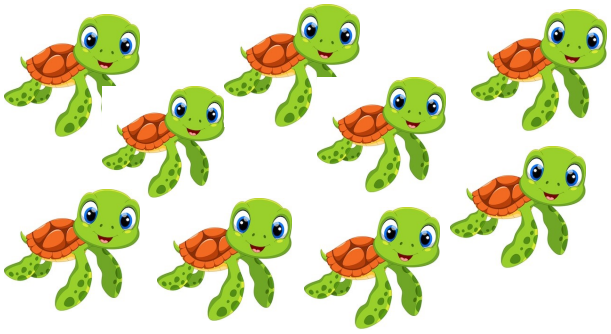

+ 5=

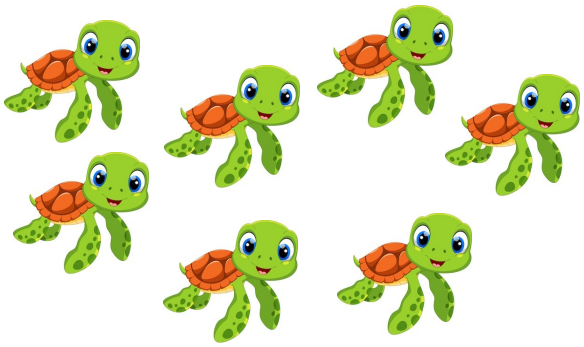

+ 6=

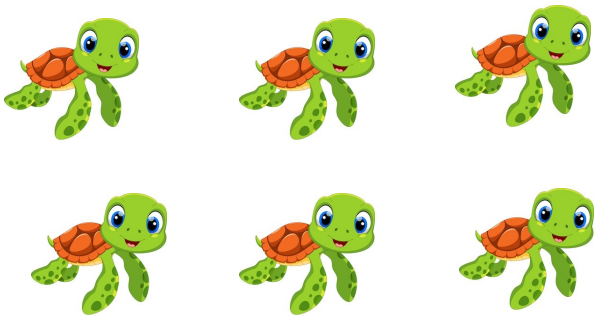

+ 6=

Thursday 25th June 2020

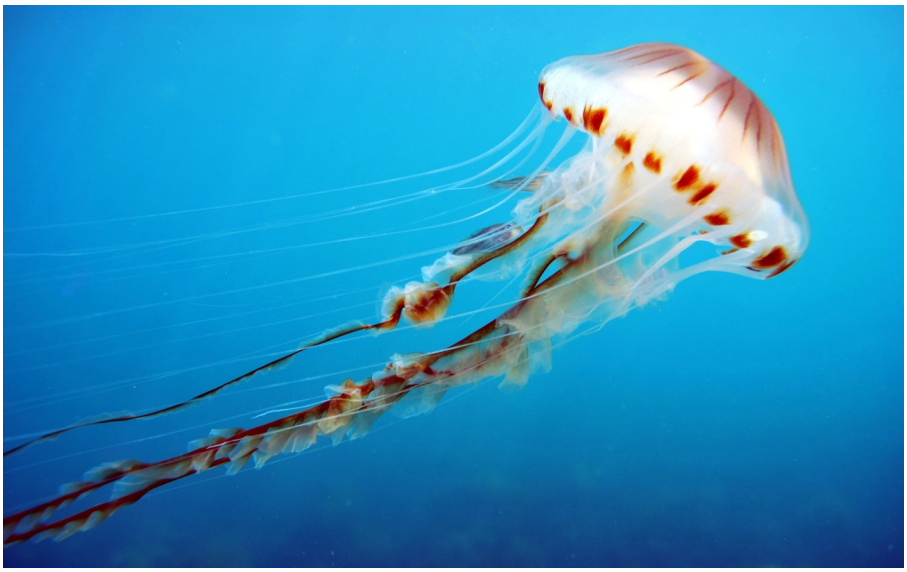

Can you write some sentences of information about a jellyfish?

Thursday 25th June 2020

Can you count the objects and write the answer in the box. Add the second number, how many do you have altogether?

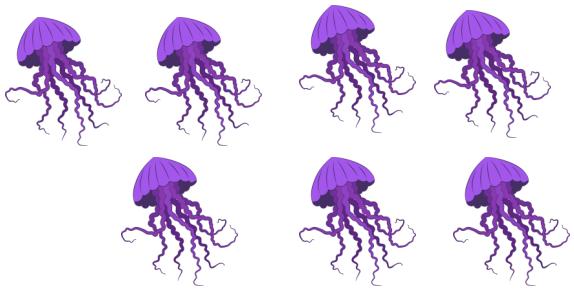

+ 5=

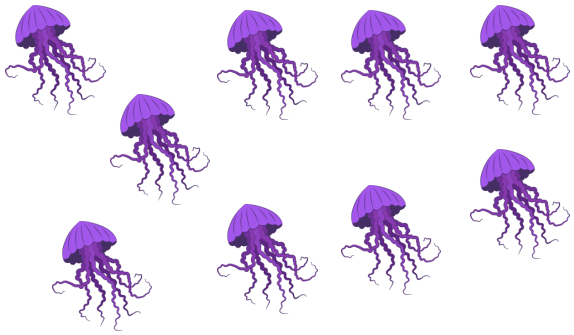

+ 4=

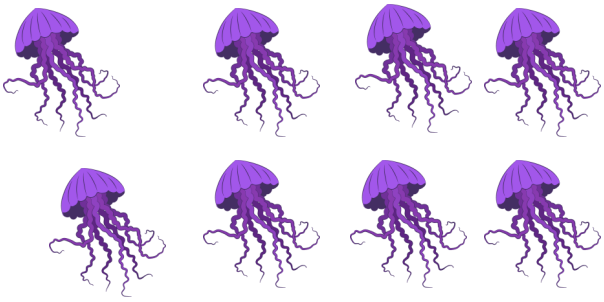

+ 5=

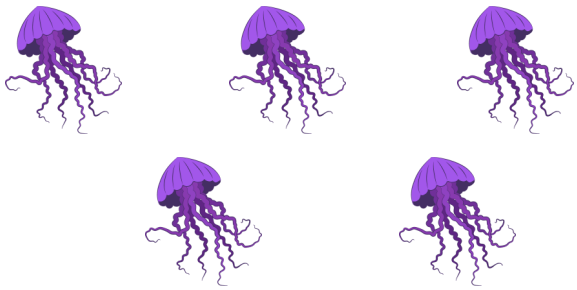

+ 6=

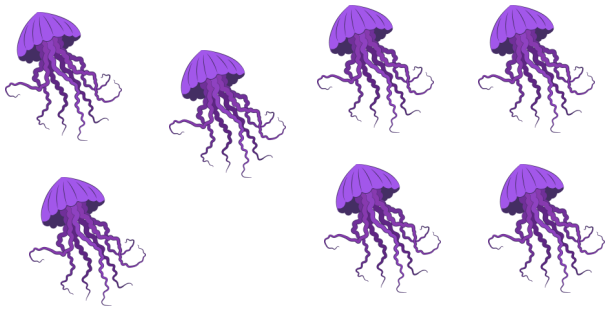

+ 6=

Friday 26th June 2020

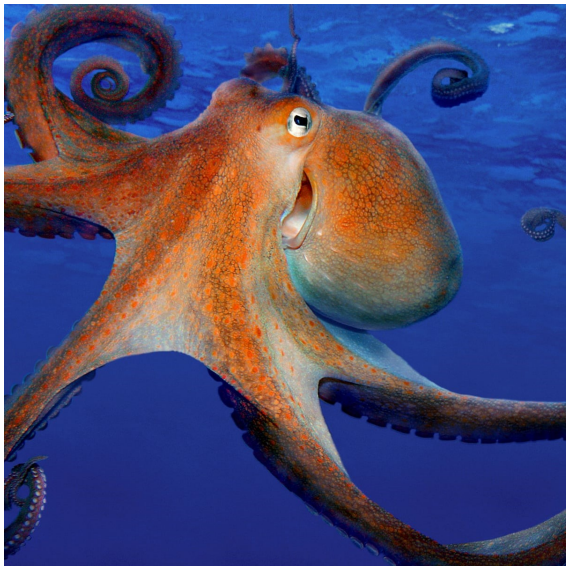

Can you write some sentences of information about an octopus?

Friday 26th June 2020

Can you look at the first number in the number sentence and show that many fingers. Now count how many octopuses you can see. How many altogether?

5 + 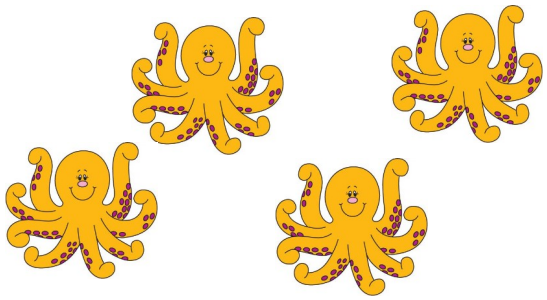 = ☐ ☐

4 + 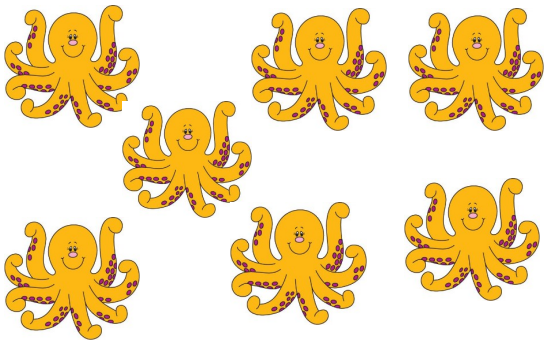 = ☐ ☐

6 + 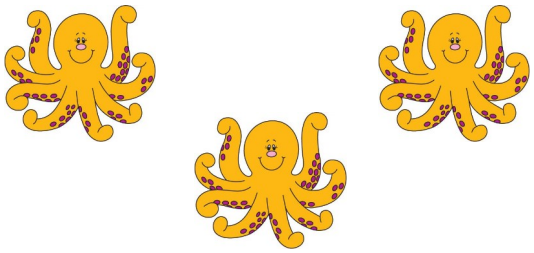 = ☐ ☐

3 + 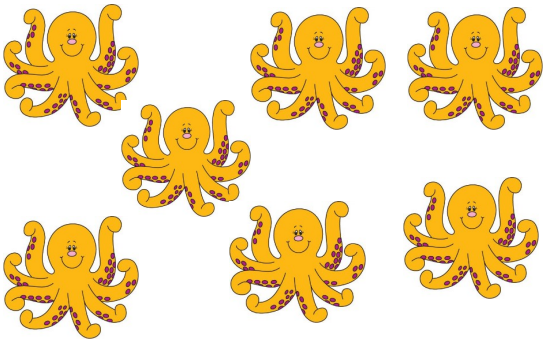 = ☐ ☐

7 + 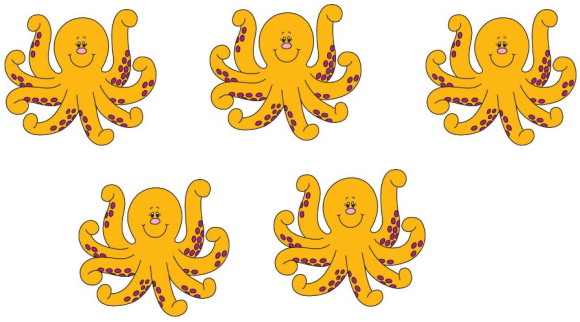 = ☐ ☐