Recognising Coins and Notes

Coins and Notes

Whole Class

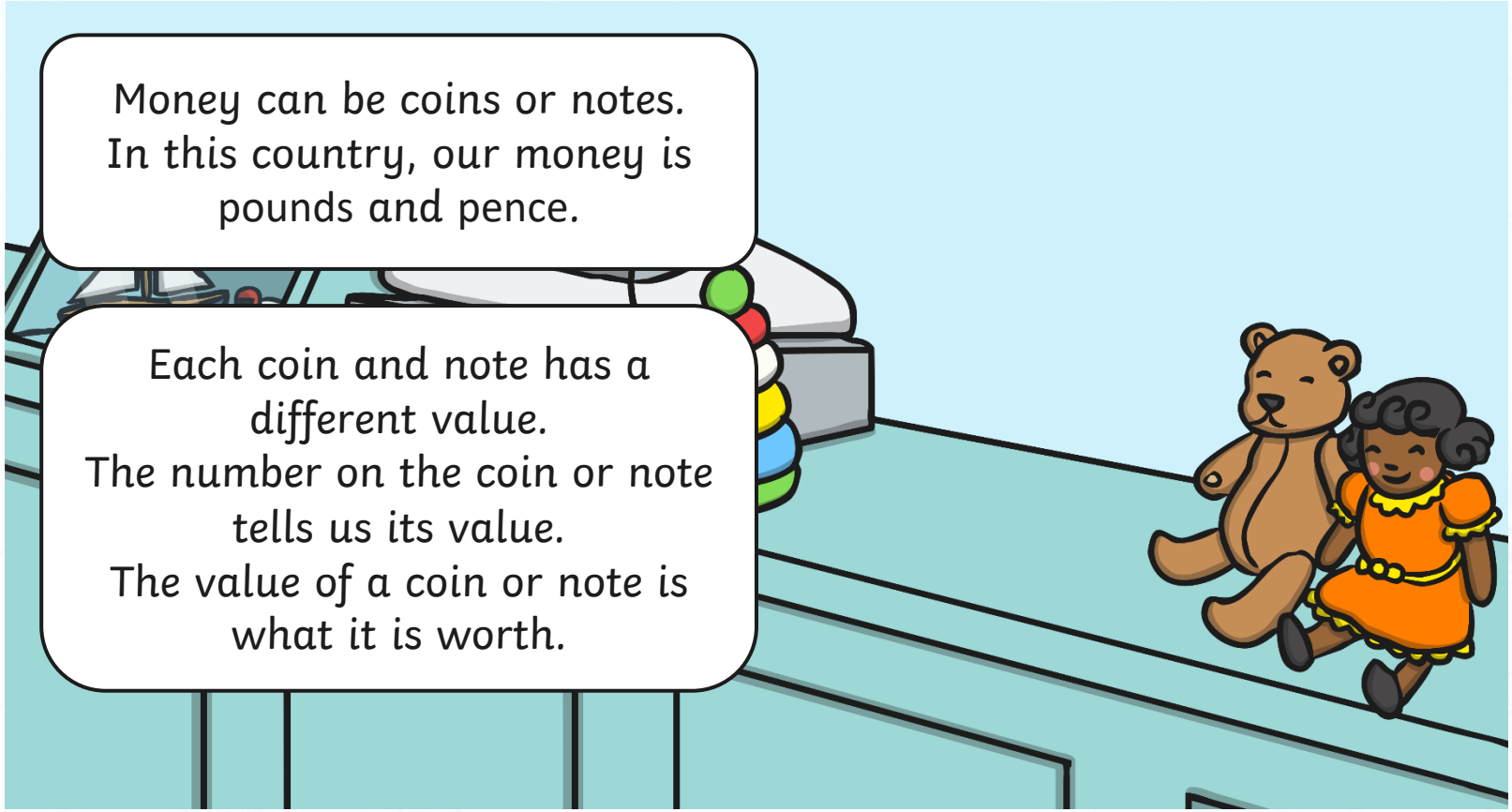

When we need to pay for things, we use money.

twinkl.com

Coins and Notes

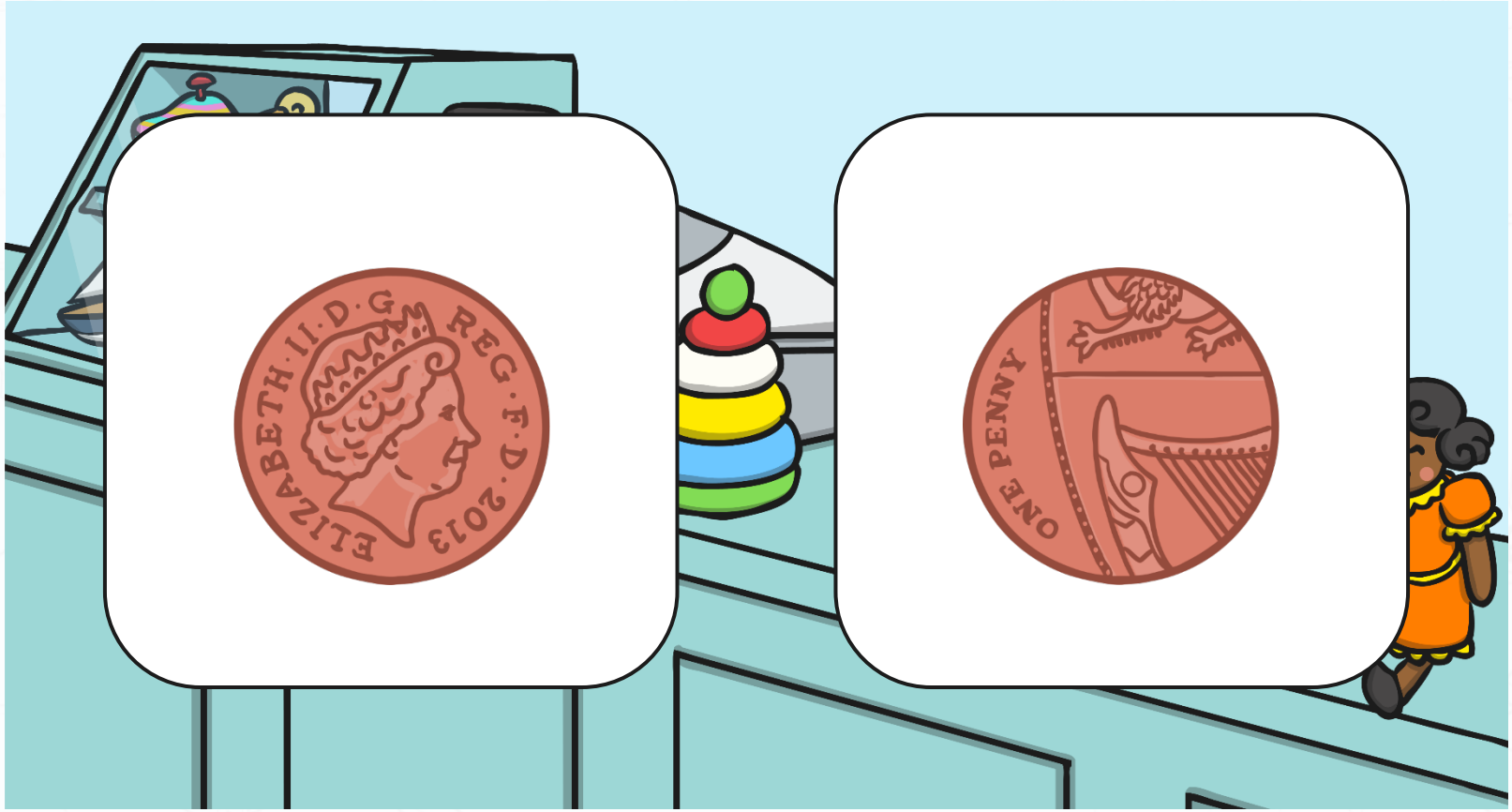

1p

twinkl.com

Coins and Notes

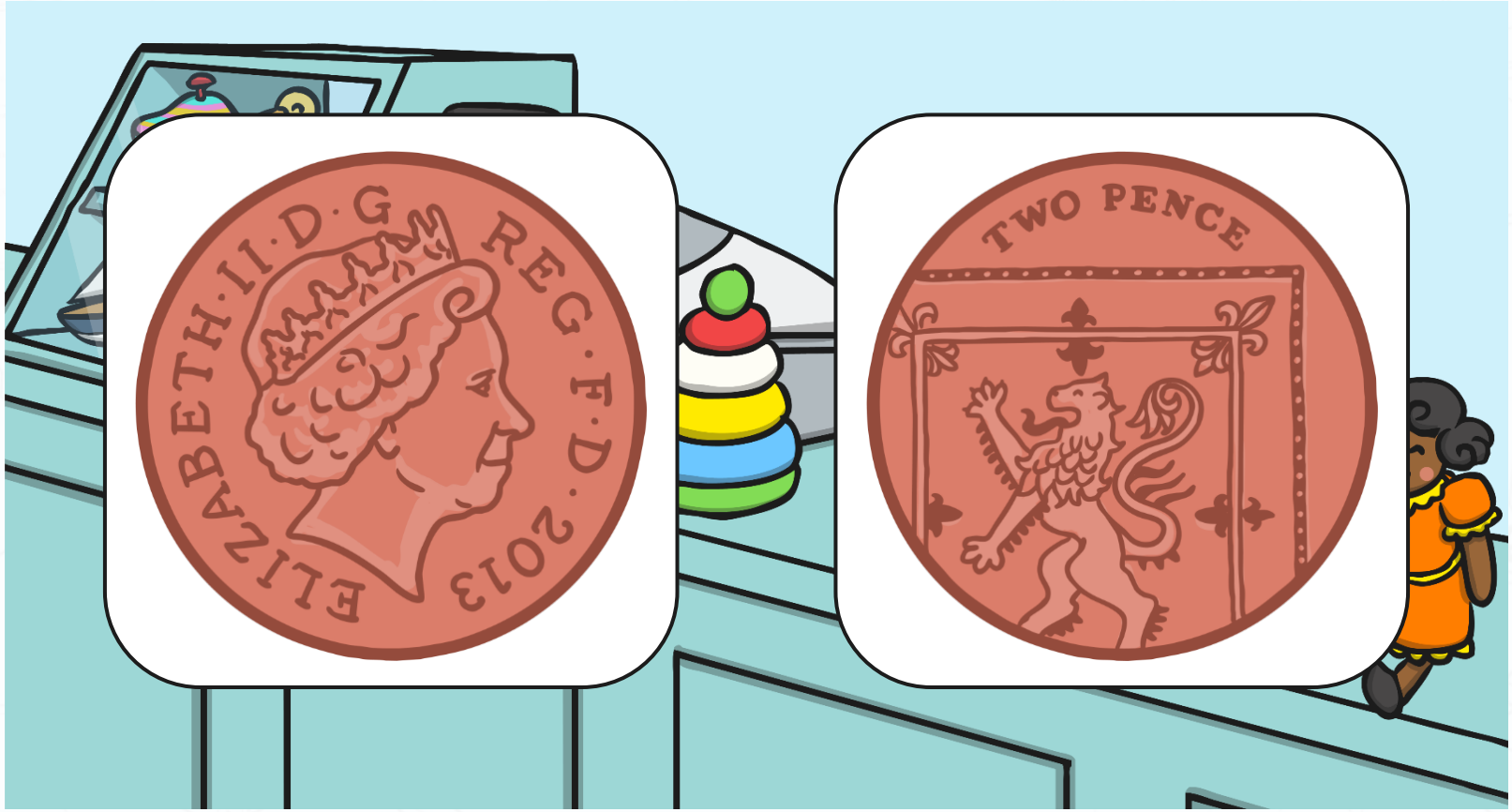

2p

twinkl.com

Coins and Notes

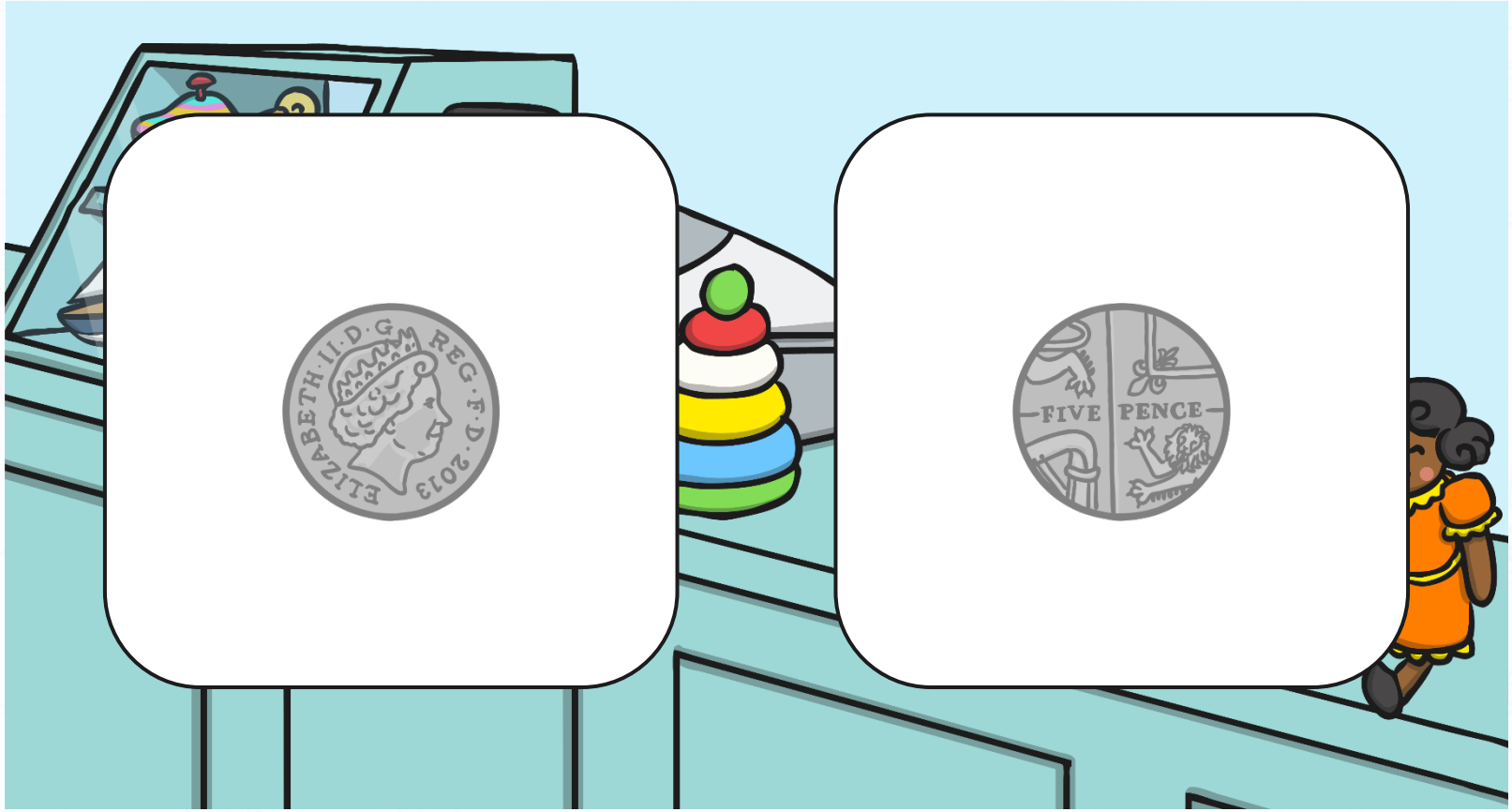

5p

twinkl.com

Coins and Notes

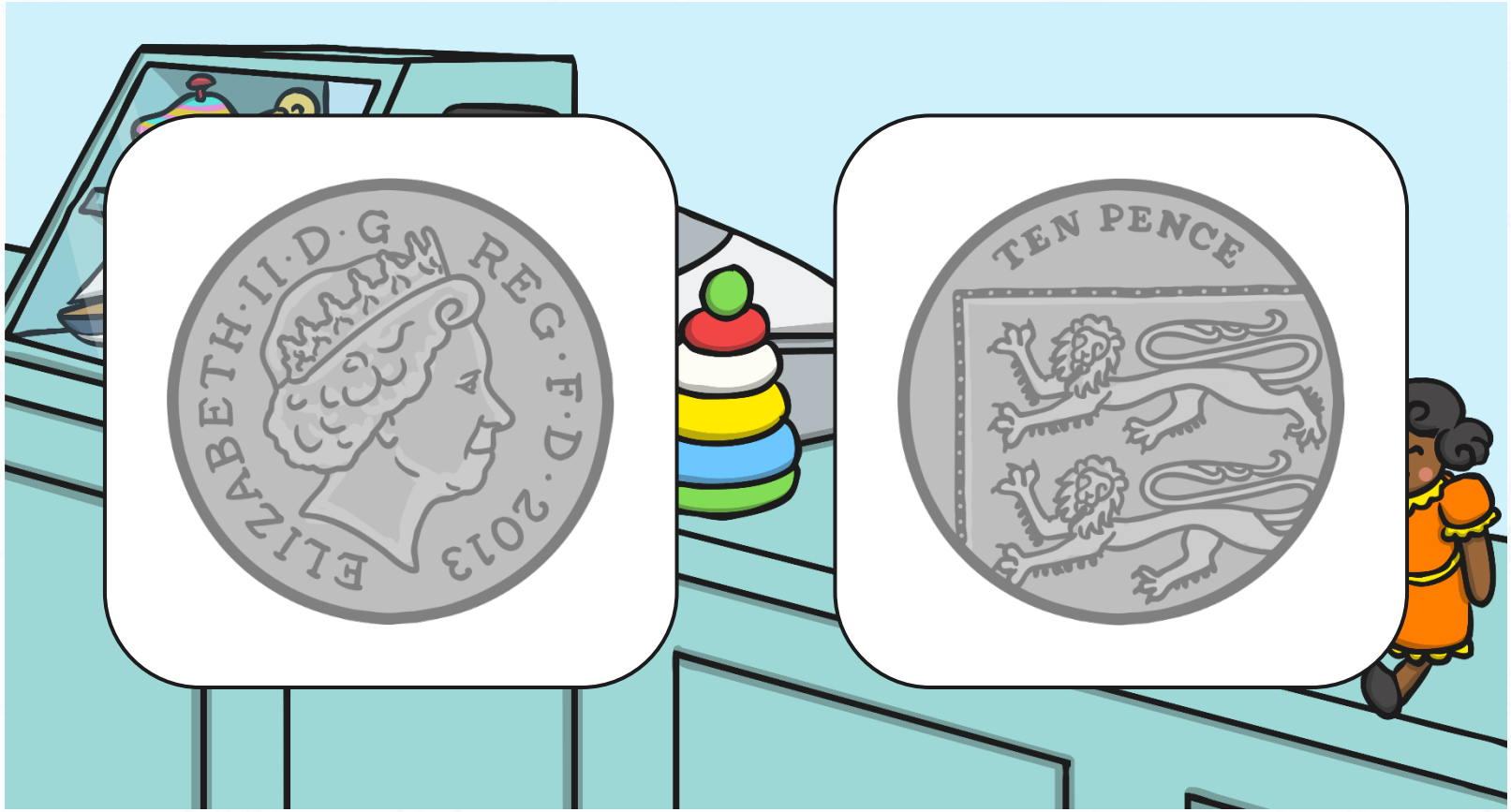

10p

twinkl.com

Coins and Notes

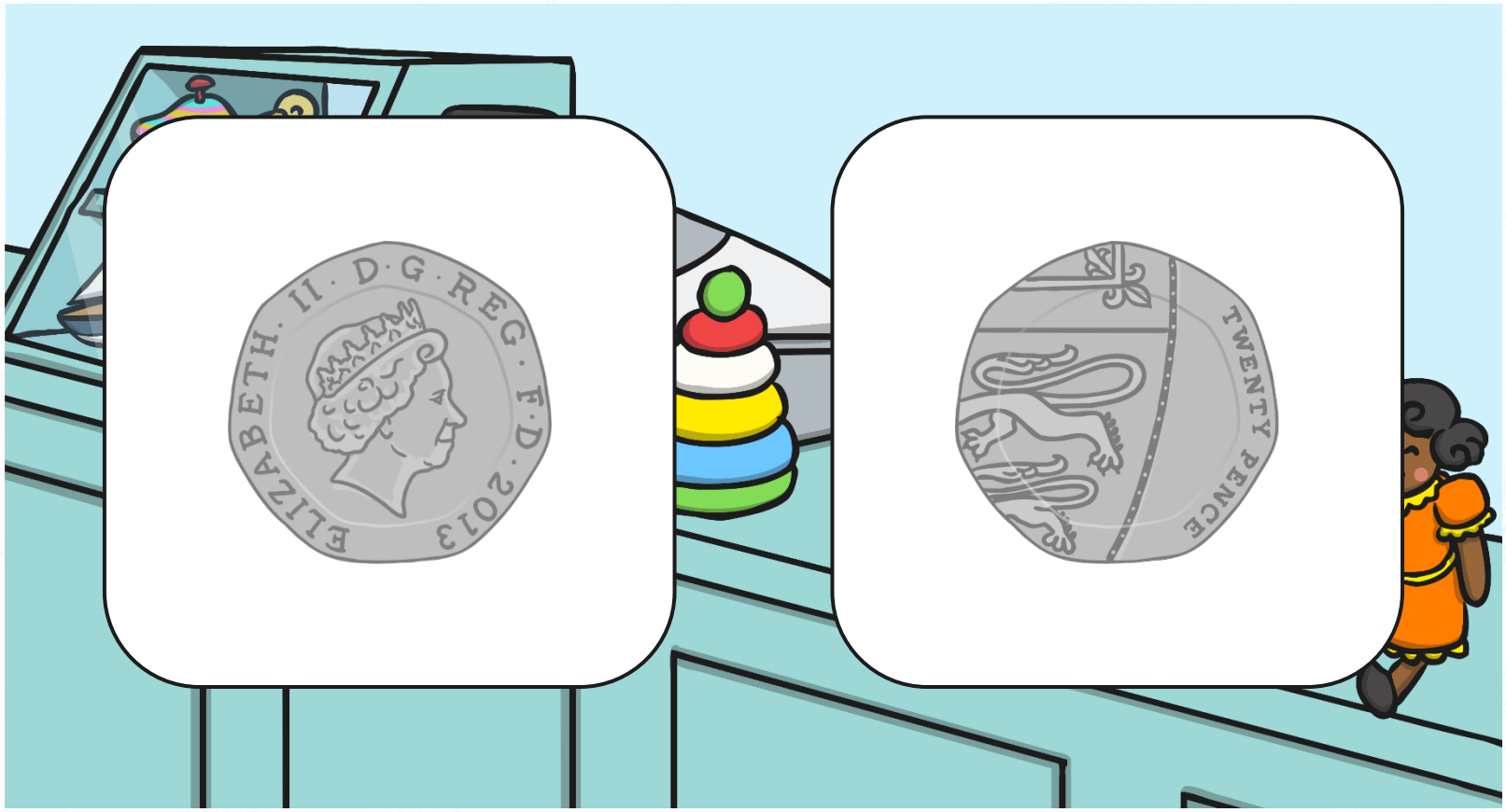

20p

twinkl.com

Coins and Notes

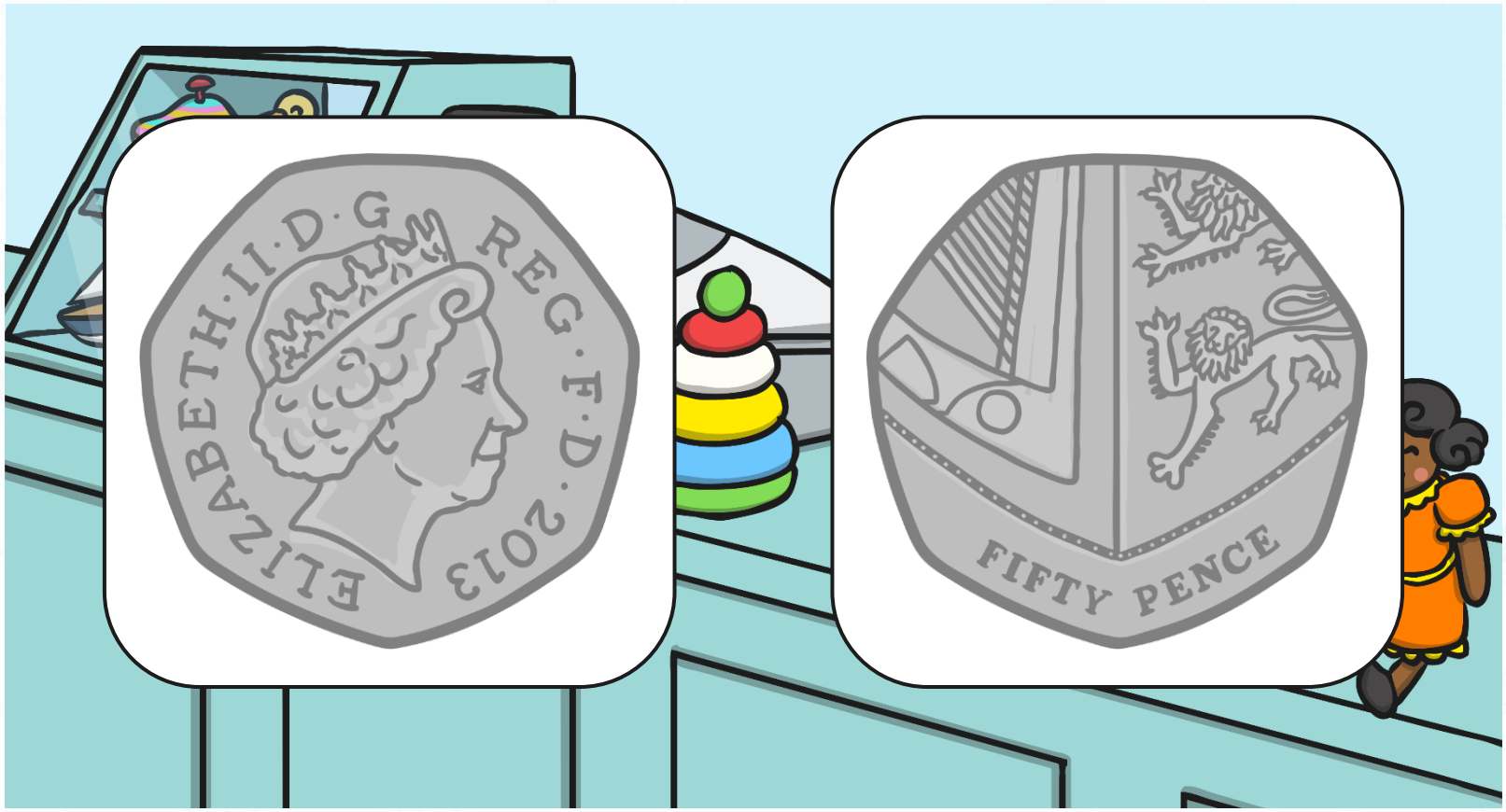

50p

twinkl.com

Coins and Notes

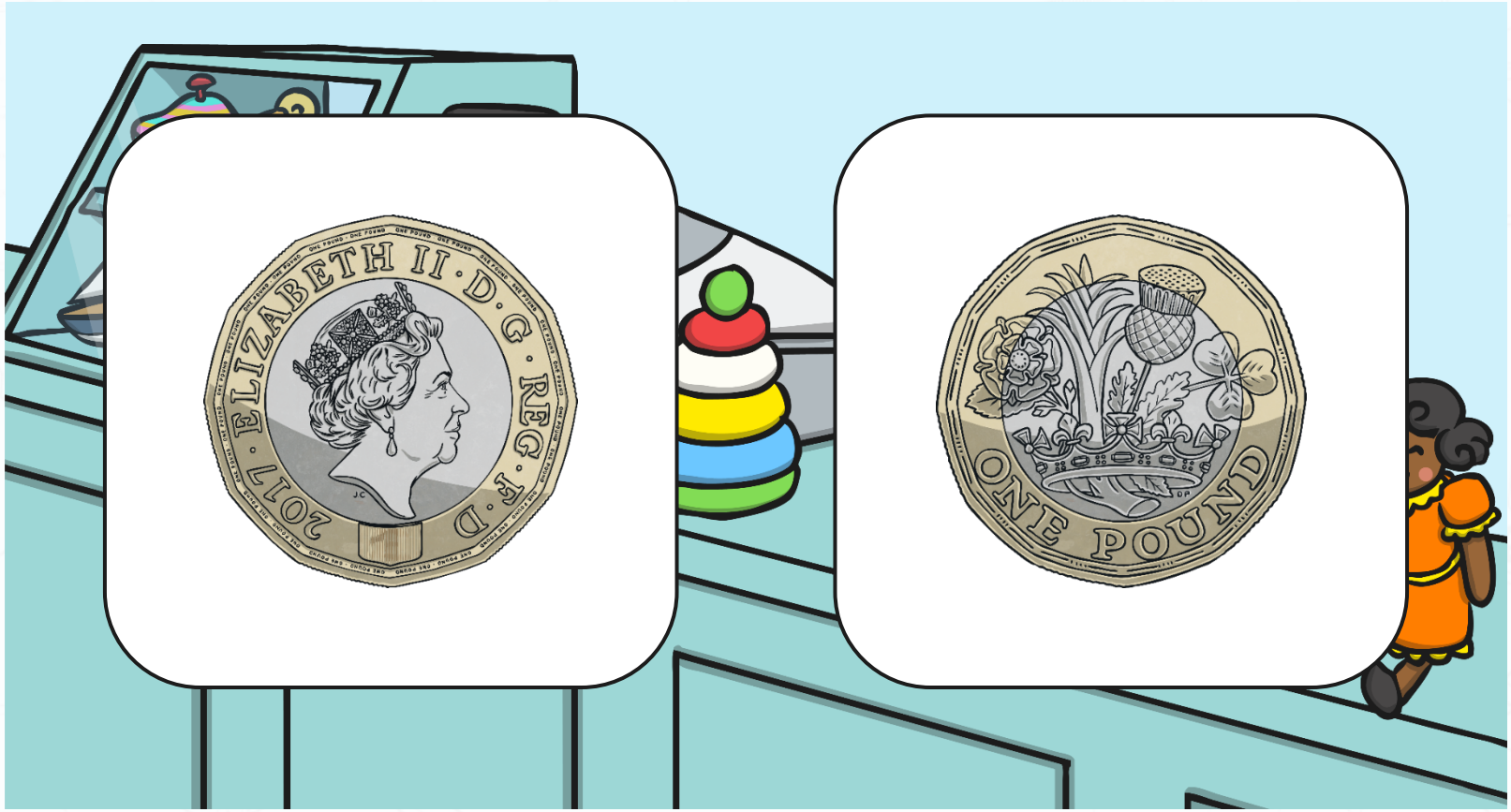

£1

twinkl.com

Coins and Notes

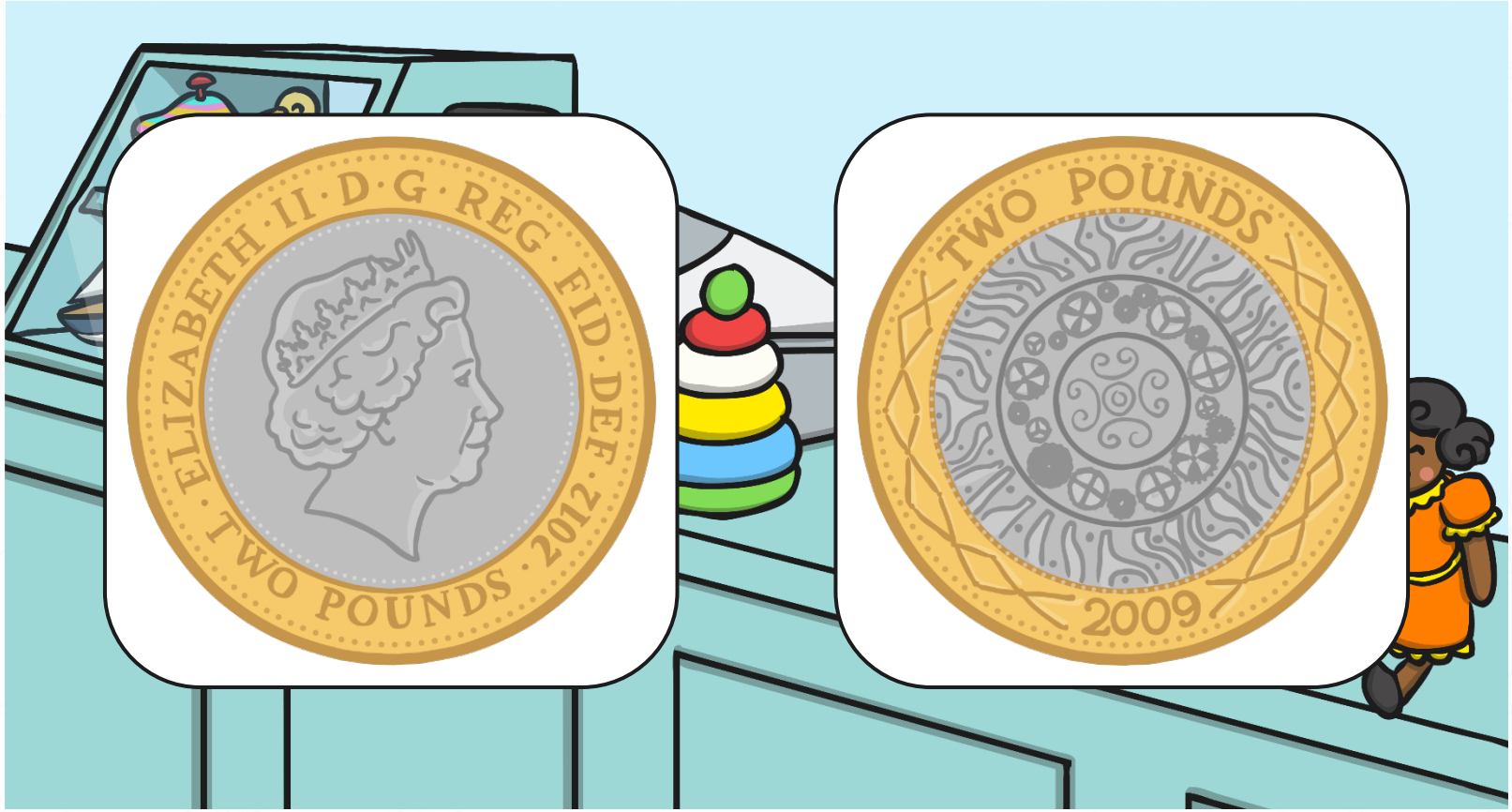

£2

twinkl.com

Coins and Notes

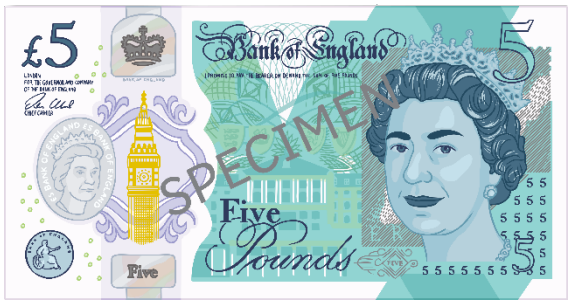

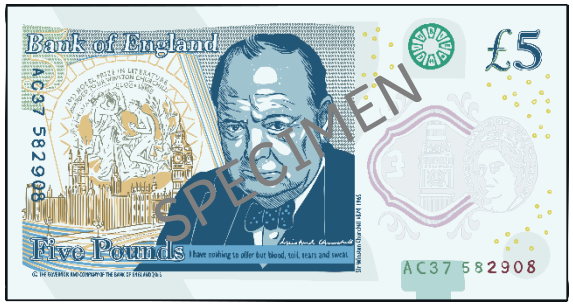

£5

twinkl.com

Coins and Notes

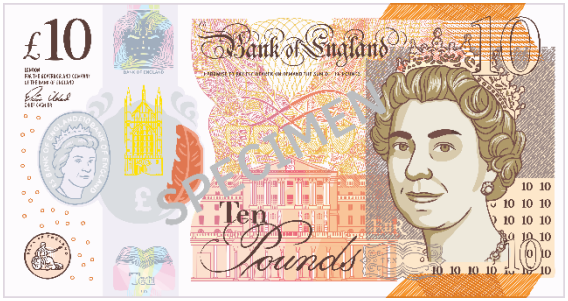

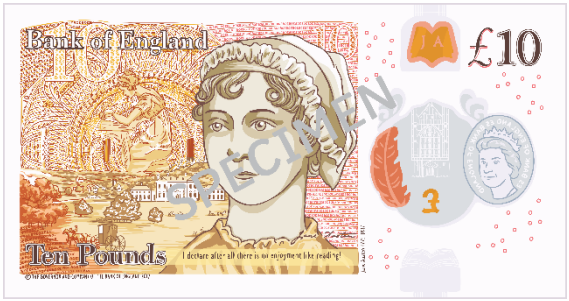

£10

twinkl.com

Coins and Notes

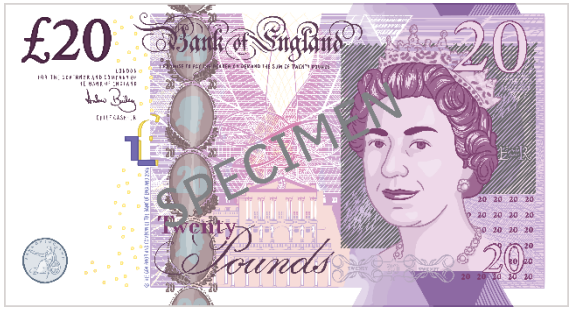

£20

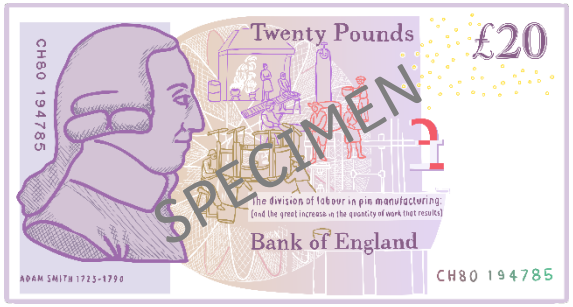

twinkl.com

Which Coin?

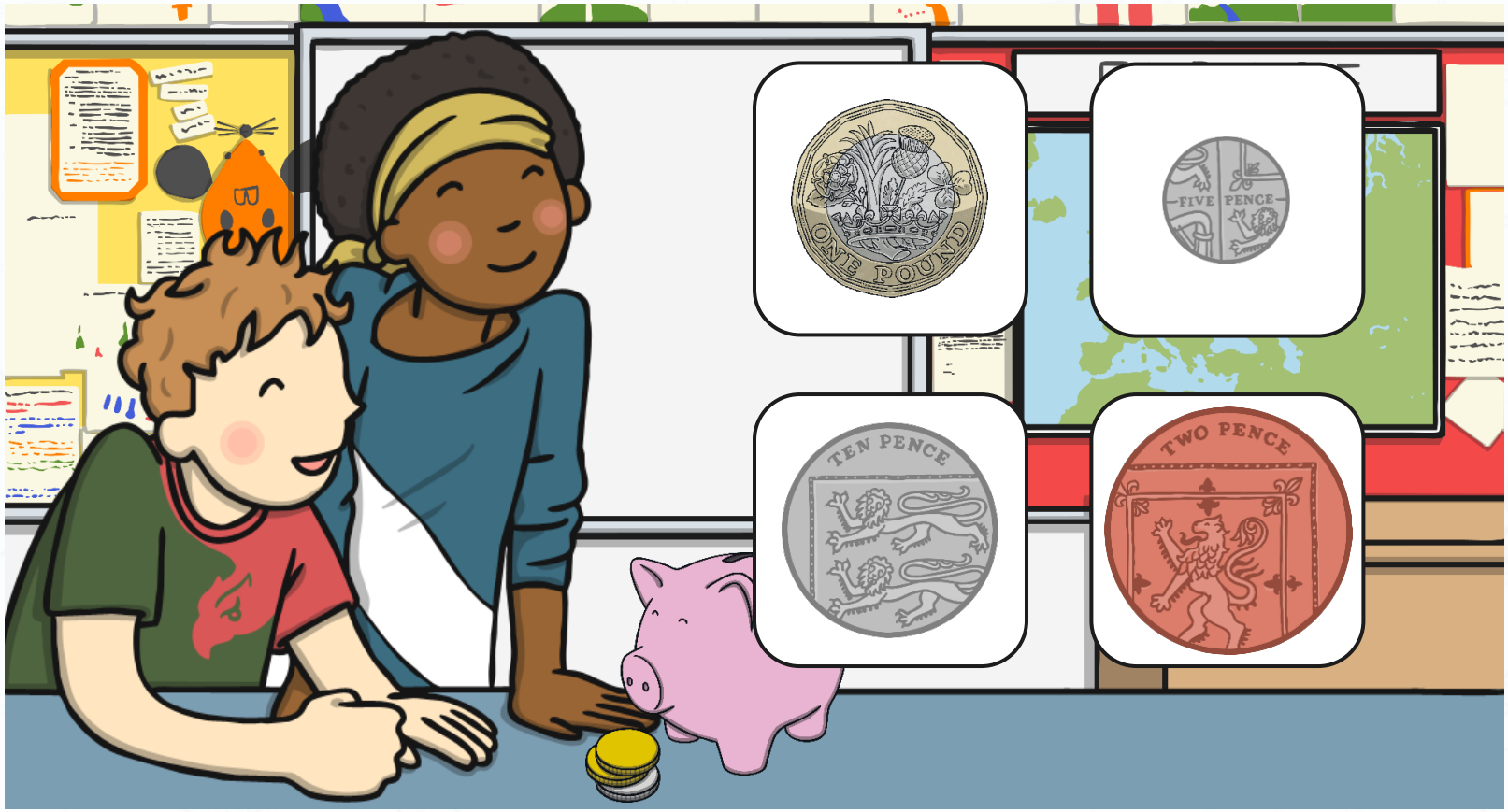

Which coin am I pointing to? Write it down on your whiteboard.

twinkl.com

Which Coin?

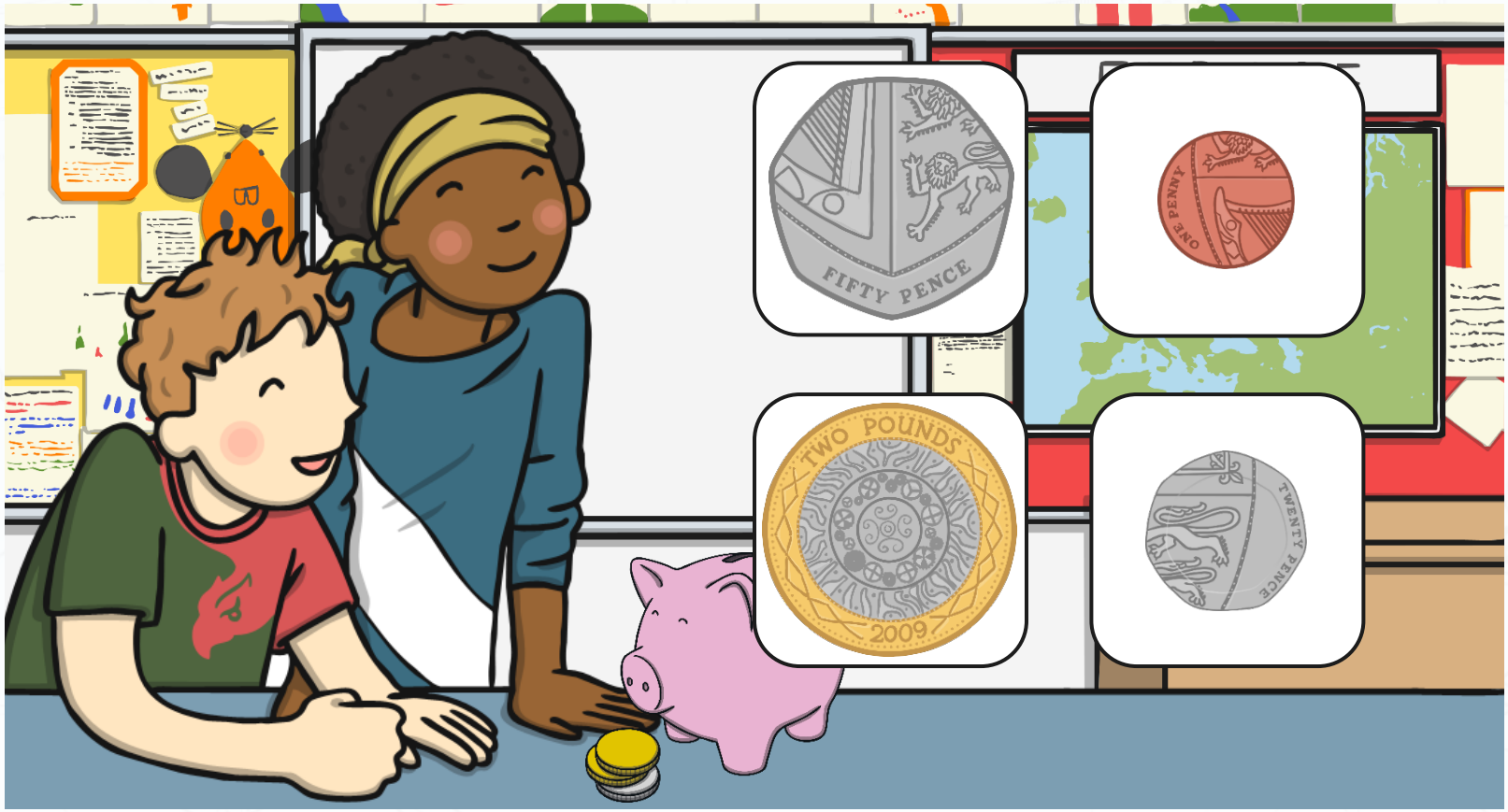

Which coin am I pointing to? Write it down on your whiteboard.

twinkl.com

Which Coin?

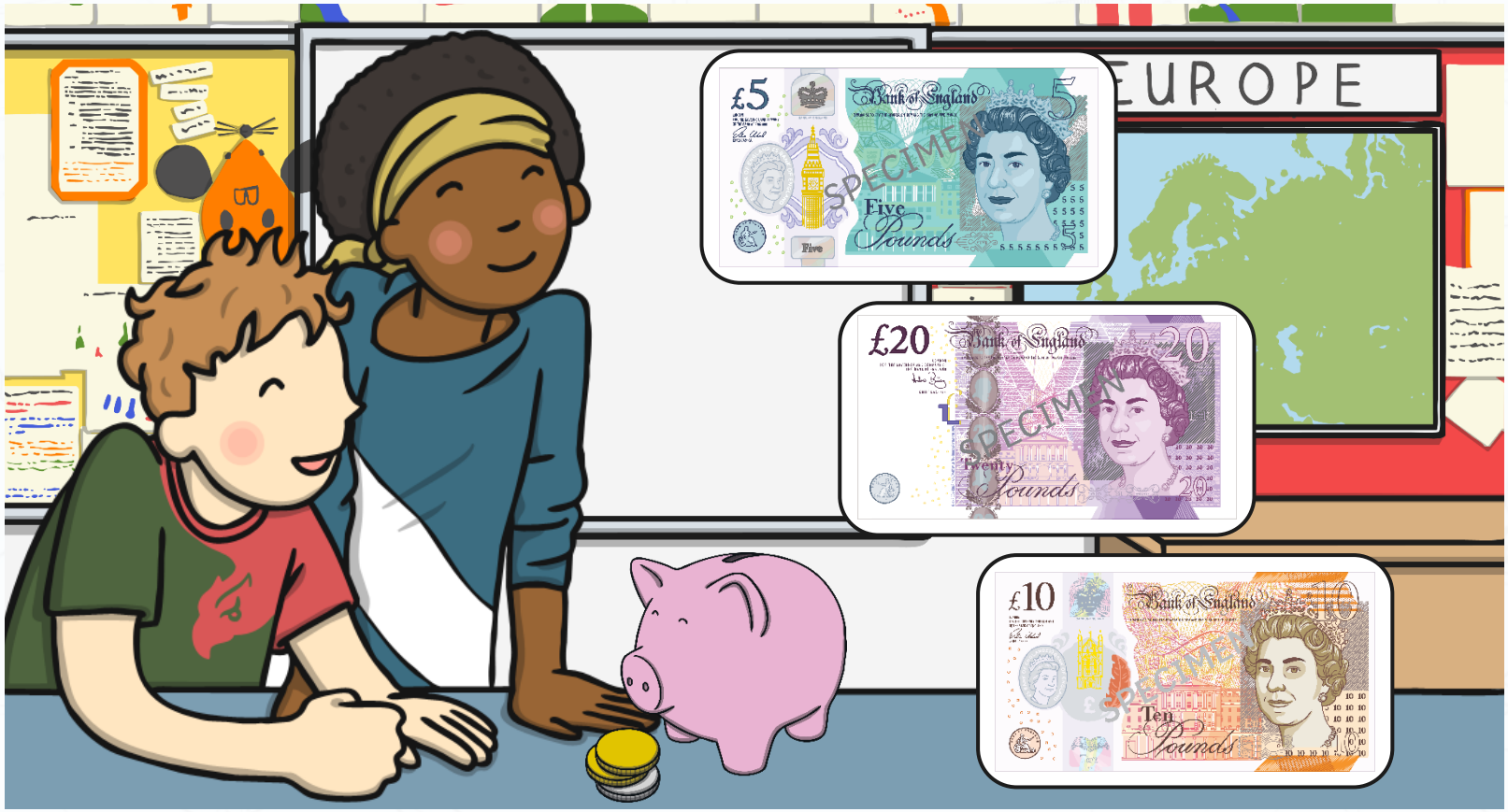

Which note am I pointing to? Write it down on your whiteboard.

twinkl.com

Pounds or Pence?

Some coins are worth pence and some coins are worth pounds.

Pence are small amounts of money.

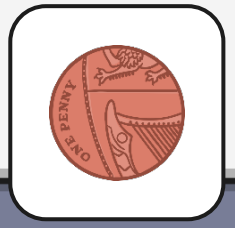

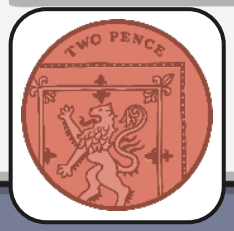

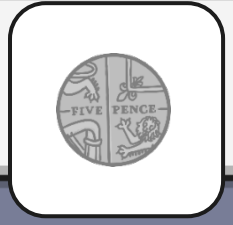

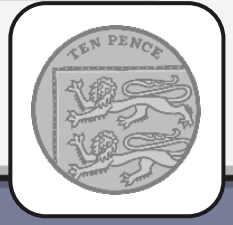

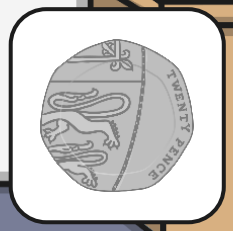

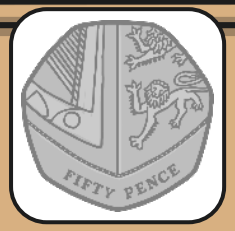

These coins are worth pence (p).

This is the sign for pence:

p

twinkl.com

Pounds or Pence?

Some coins are worth pence and some coins are worth pounds.

Notes are always worth pounds.

Pounds are bigger amounts of money.

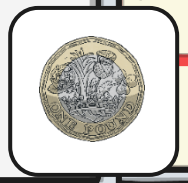

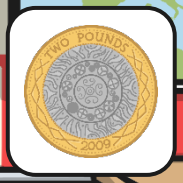

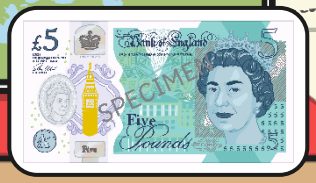

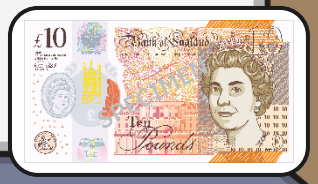

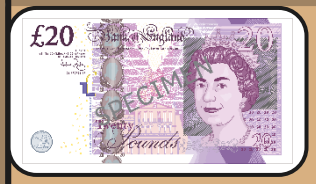

These coins and notes are worth pounds (£).

This is the sign for pounds:

£

twinkl.com

Pounds or Pence?

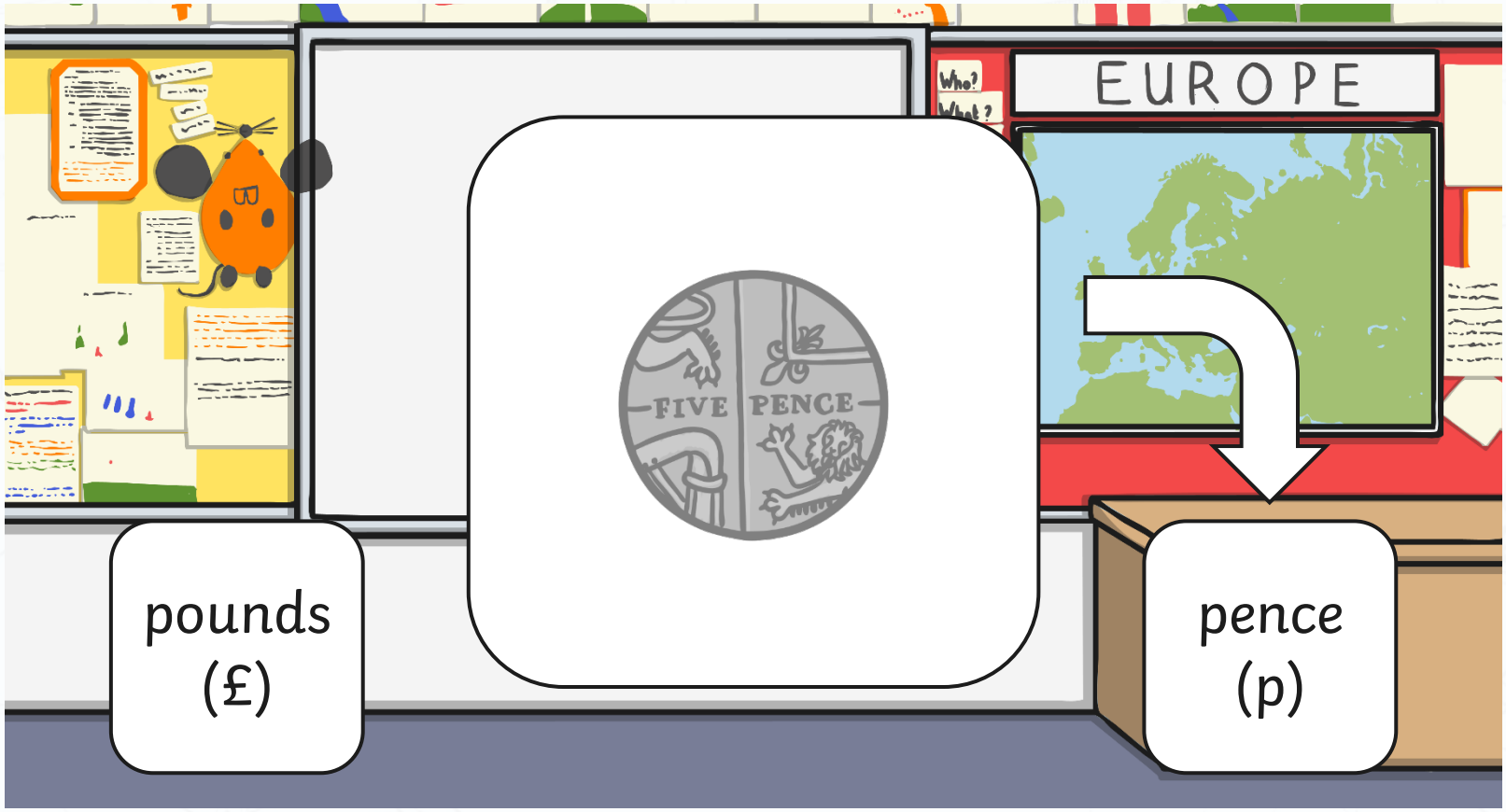

Is this coin worth pounds or pence?

twinkl.com

Pounds or Pence?

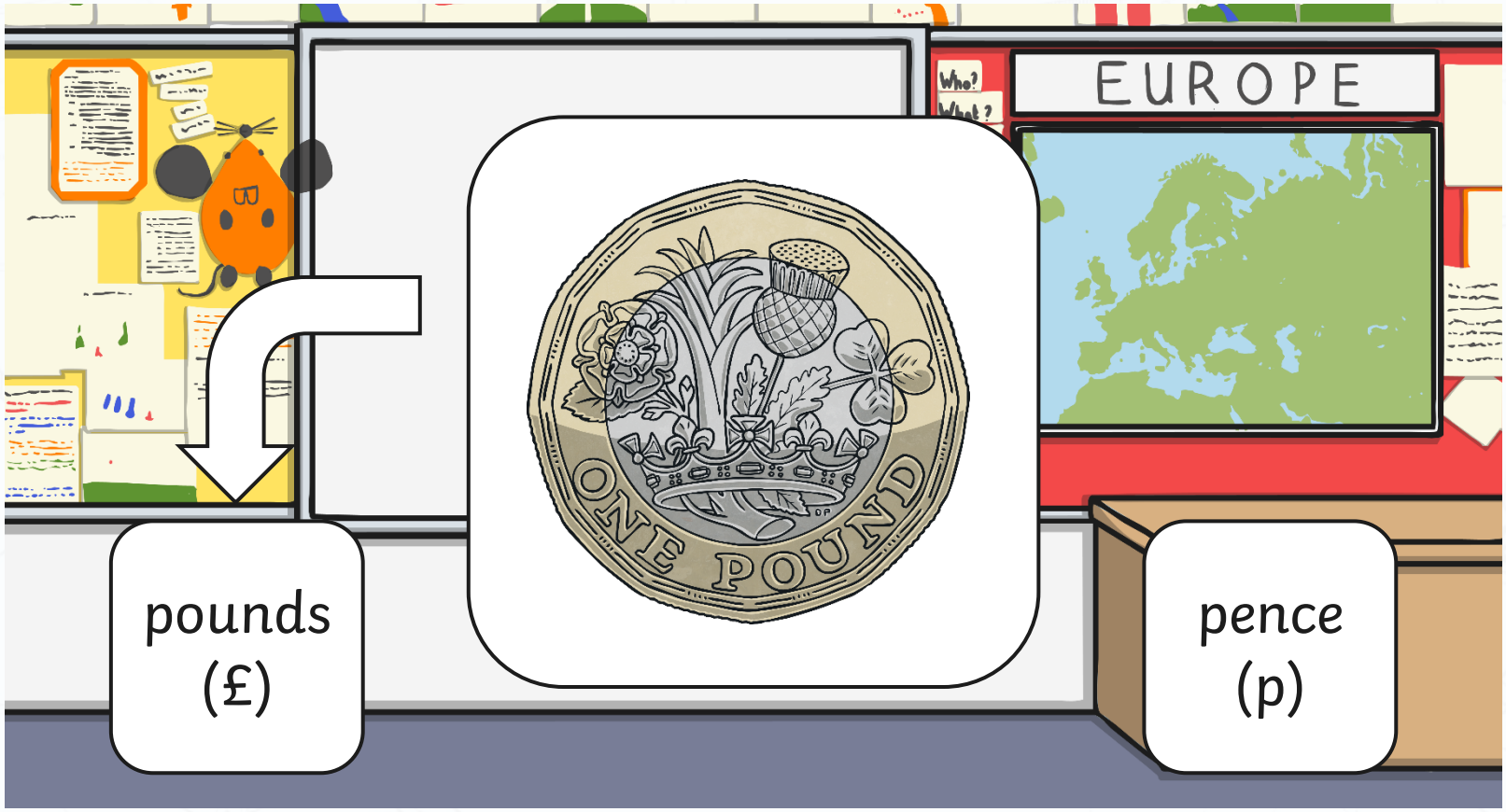

Is this coin worth pounds or pence?

twinkl.com

Pounds or Pence?

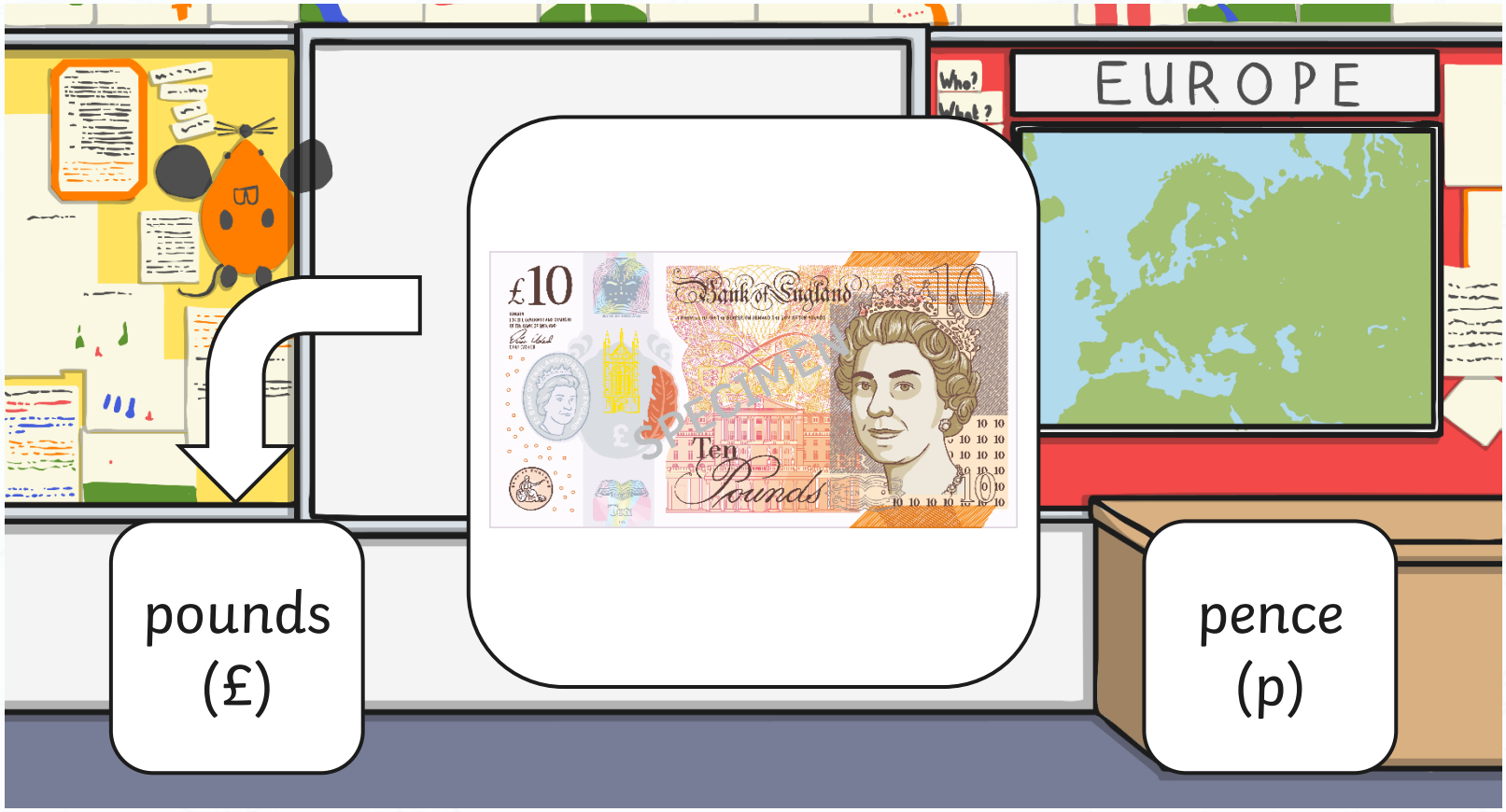

Is this coin worth pounds or pence?

twinkl.com

Pounds or Pence?

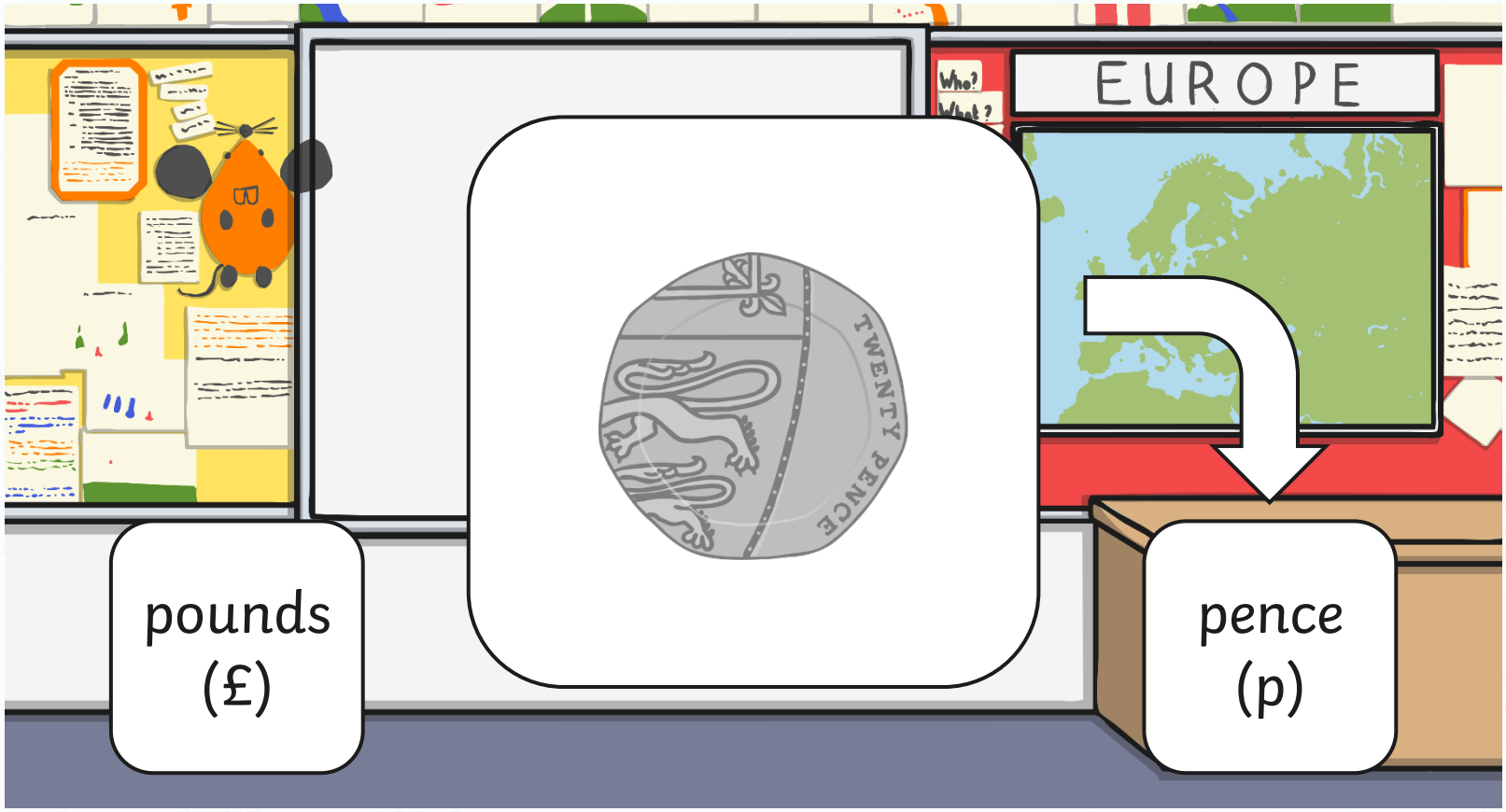

Is this coin worth pounds or pence?

twinkl.com

Pounds or Pence?

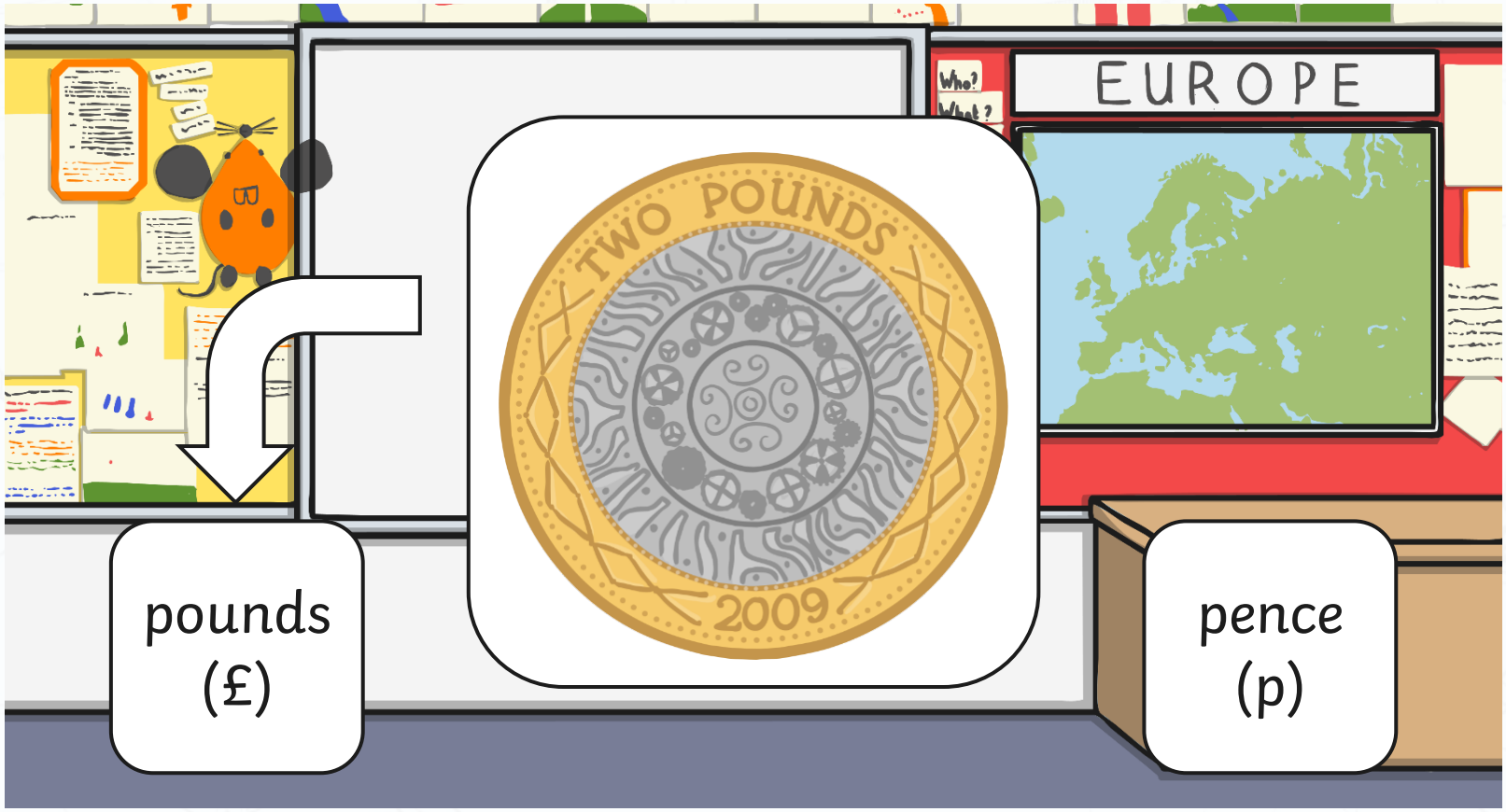

Is this coin worth pounds or pence?

twinkl.com

Pounds or Pence?

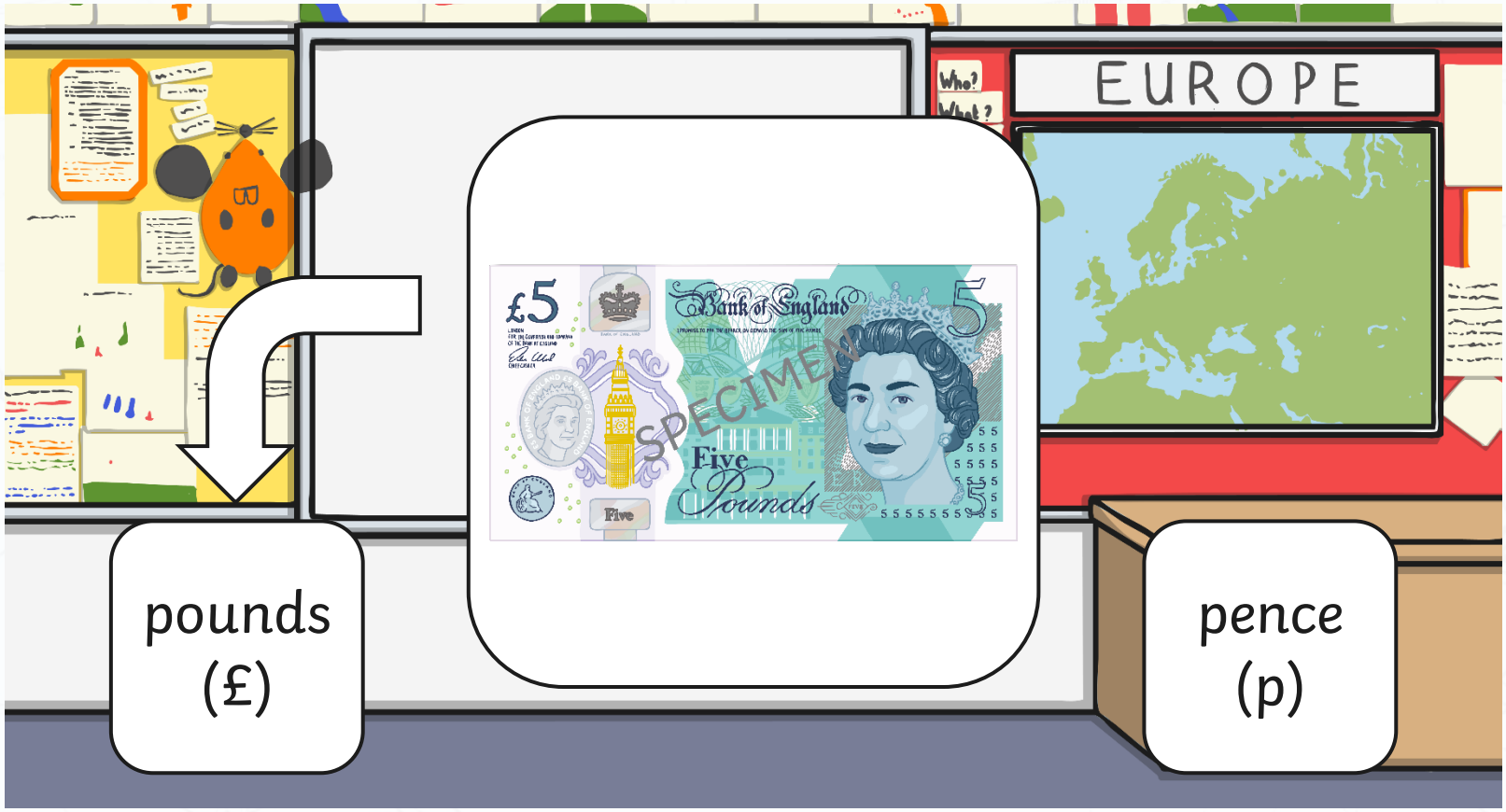

Is this coin worth pounds or pence?

twinkl.com

Coins and Notes Activities

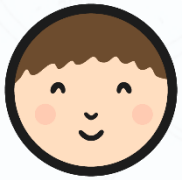

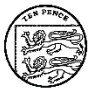	_____ p
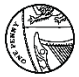	_____ p
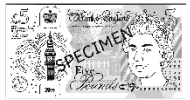	£ _____
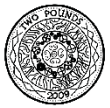	£ _____
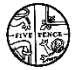	_____ p
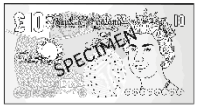	£ _____

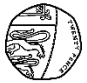	_____ p
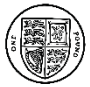	£ _____
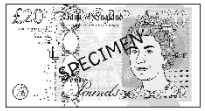	£ _____
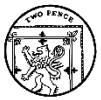	_____ p
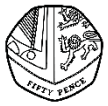	_____ p

twinkl.com

Diving into Mastery

Dive in by completing your own activity!

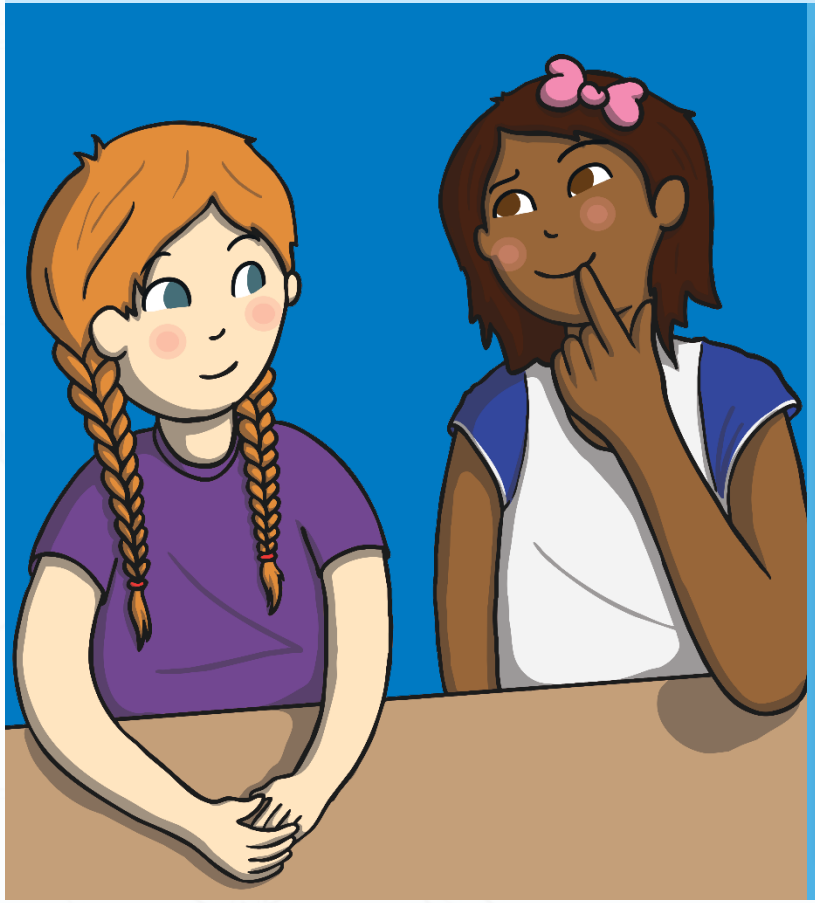

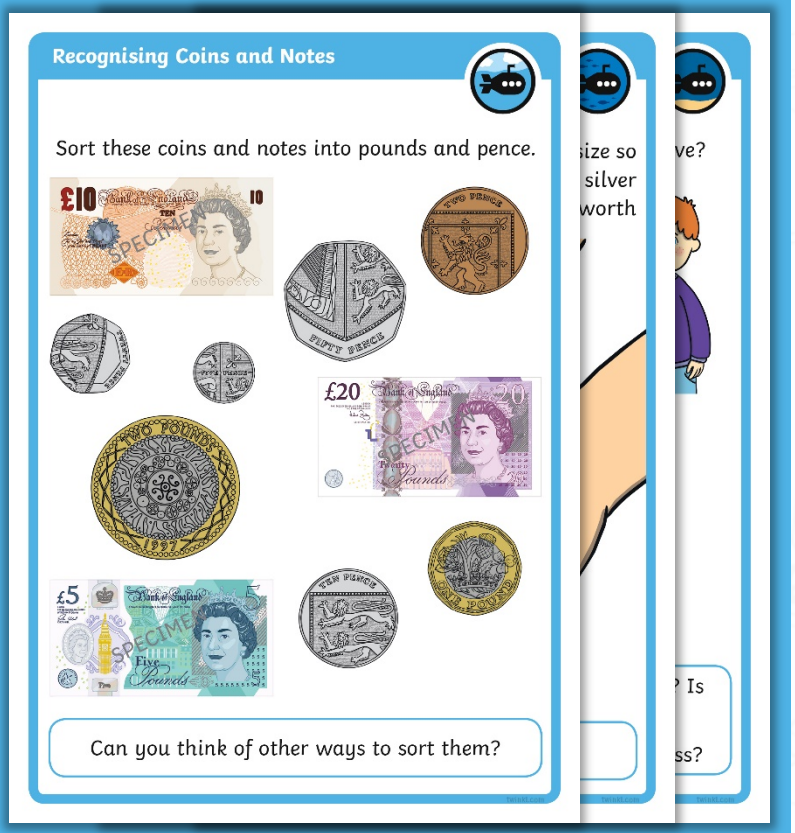

twinkl.com